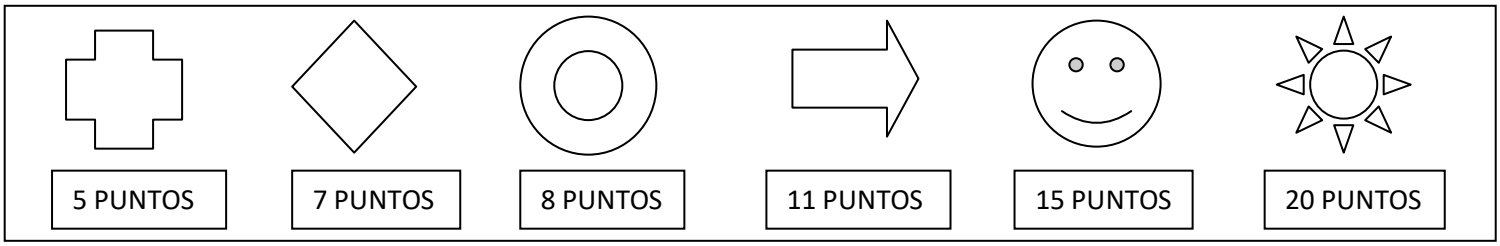

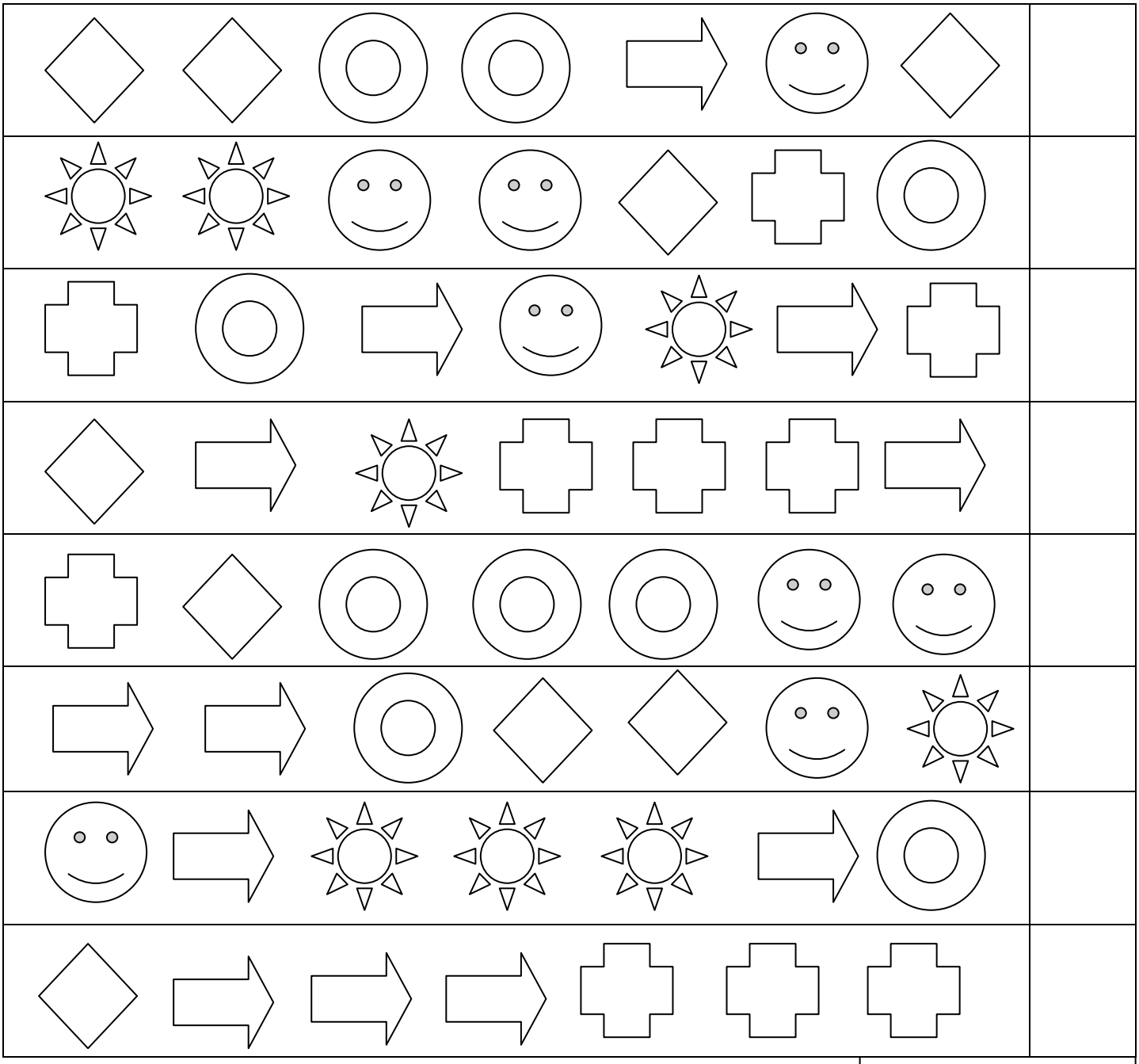

TENIENDO EN CUENTA EL VALOR DE CADA FIGURA QUE APARECE EN EL RECUADRO SUPERIOR, CALCULA EL VALOR DEL CONJUNTO DE FIGURAS DE CADA FILA.

TOTAL=

ESCRIBE EL NOMBRE DE 15 FLORES: